Name _____ Date _____

Which has more? The 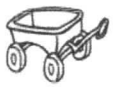 or 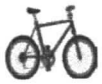 ?

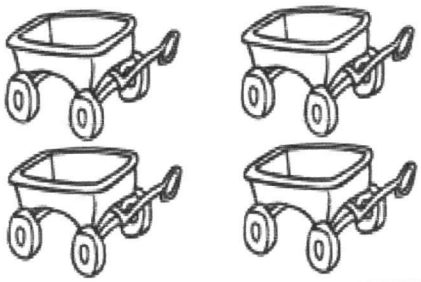

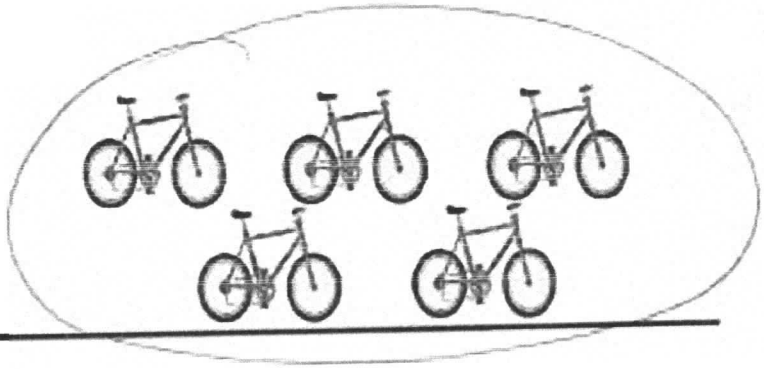

Circle the set that has more.

Five is more than four!

Which has fewer? The 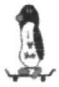 or 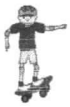 ?

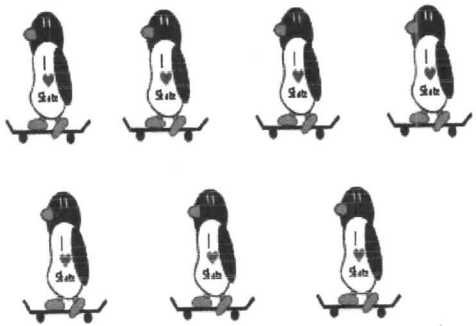

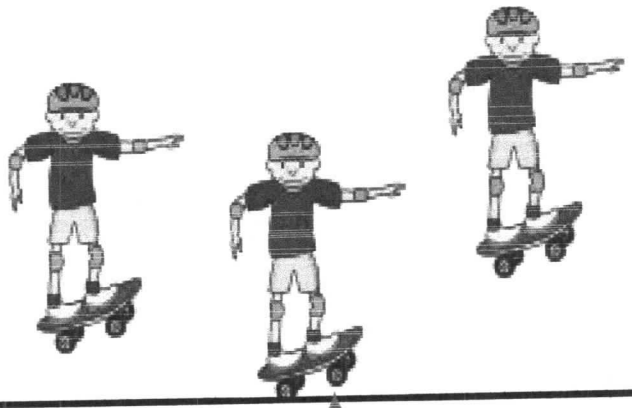

Circle the set that has fewer.

Which has fewer? The 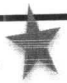 or 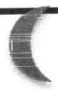 ?

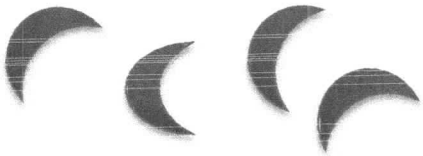

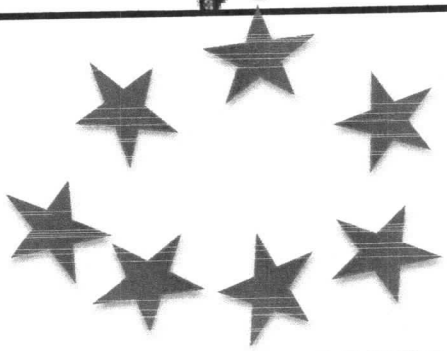

Circle the set that has fewer.

On the back of your paper, draw a set of 5 books. Draw some apples.
Are there fewer apples or fewer books?

BY-NC-SA This work is licensed under a Creative Commons Attribution-NonCommercial-ShareAlike 3.0 Unported License